Name: Date:

Winter Subtraction Practice

These snowflakes look so empty...
Write the answer to the math question in the snowflake.

2 - 1 =

4 - 2 =

3 - 3 =

3 - 1 =

4 - 4 =

4 - 1 =

5 - 2 =

6 - 3 =

5 - 3 =

6 - 2 =

7 - 7 =

6 - 4 =

7 - 1 =

8 - 4 =

7 - 2 =

8 - 6 =

10 - 1 =

9 - 5 =